Name the 3D Shape

Amazing Fact

The shape with the largest number of sides is called the rhombicosidodecahedron. Try saying that 3 times, fast!

Challenge

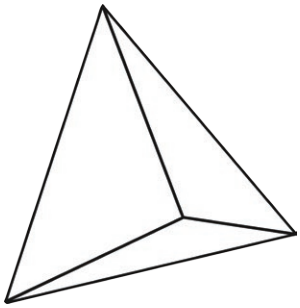

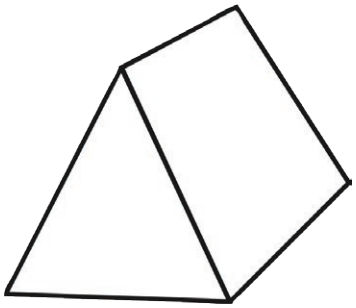

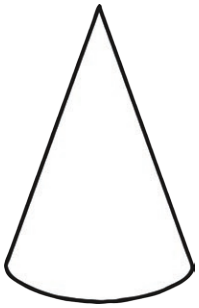

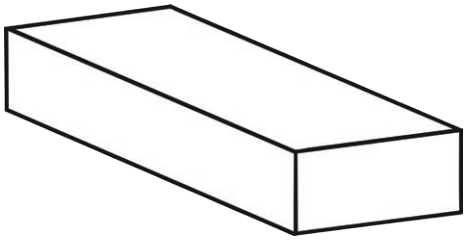

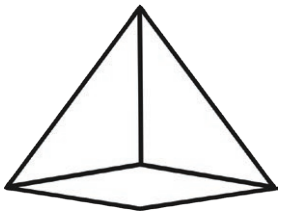

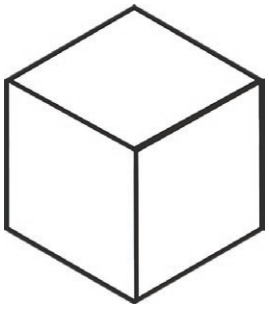

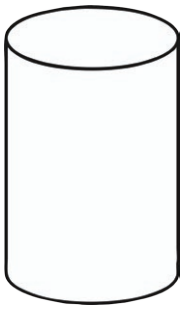

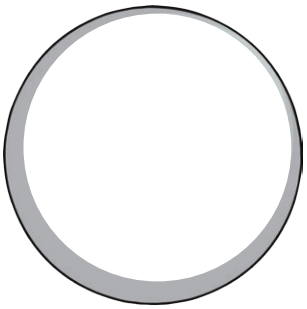

Write the name of the 3D shapes beneath each picture.

You could also try to find out:

- how many faces the rhombicosidodecahedron has;
- which 2D shapes its faces are made of;
- if you can find a rhombicosidodecahedron shape net.

Name the 3D Shape **Answers**

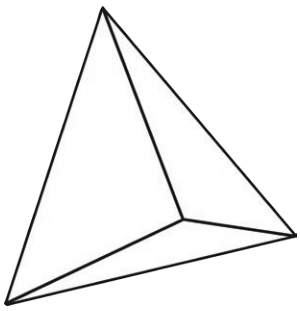

tetrahedron

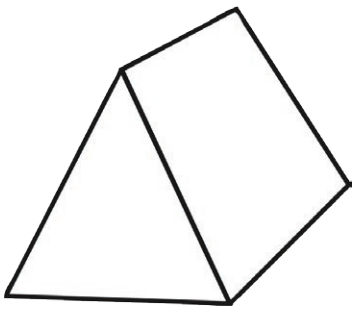

triangular prism

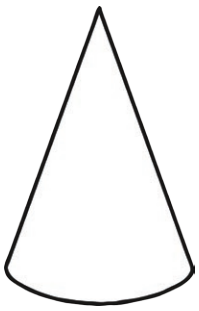

cone

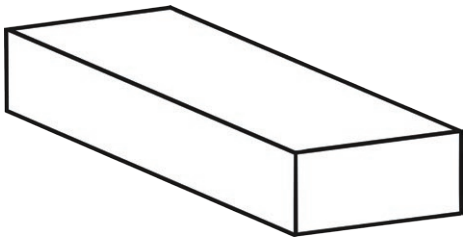

cuboid

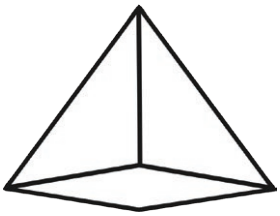

pyramid

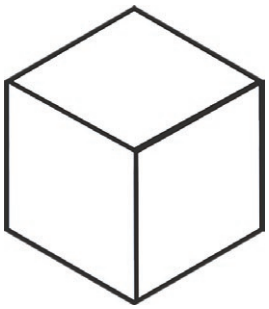

cube

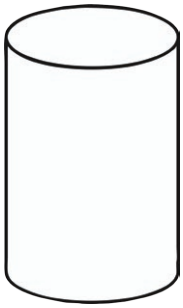

cylinder

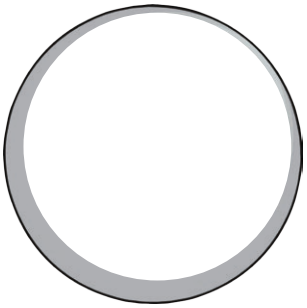

sphere